Name _____ Date _____

Octal Counting (2)

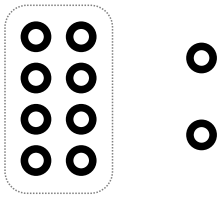

Count the objects and write the total number in octal and in decimal. The objects have been grouped by eights to make it easier to determine the octal representation.

_____ eights + _____ ones

octal _____

decimal _____

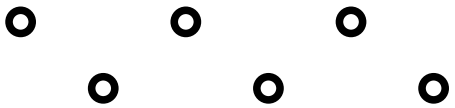

_____ eights + _____ ones

octal _____

decimal _____

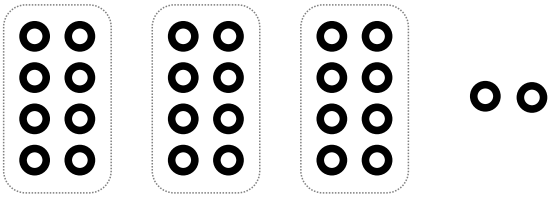

_____ eights + _____ ones

octal _____

decimal _____

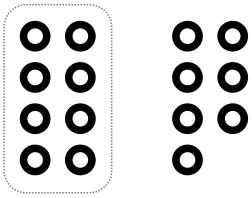

_____ eights + _____ ones

octal _____

decimal _____

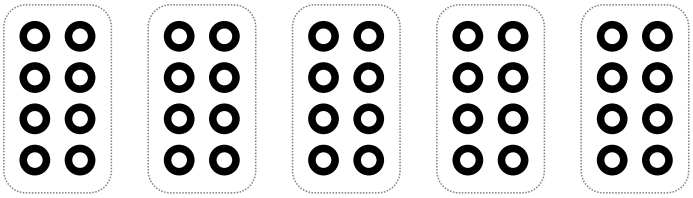

_____ eights + _____ ones

octal _____

decimal _____

CC BY-SA cse4k12.org